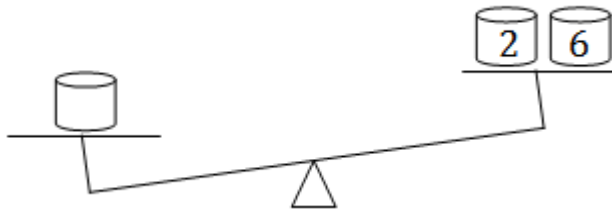


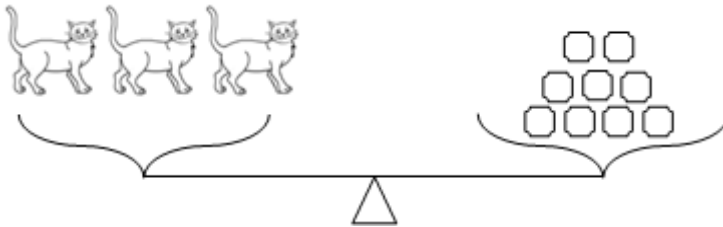
BRAIN TWISTER: BALANCING PUZZLES

1.



- a. 8
- b. 7
- c. 10

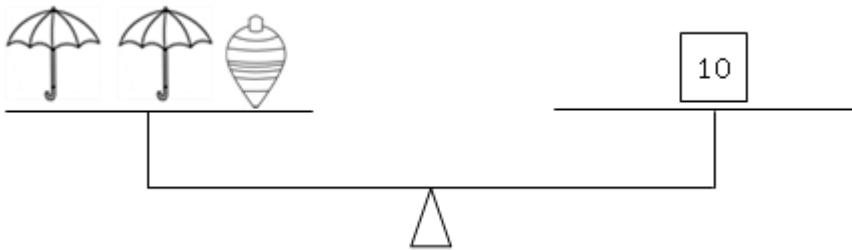
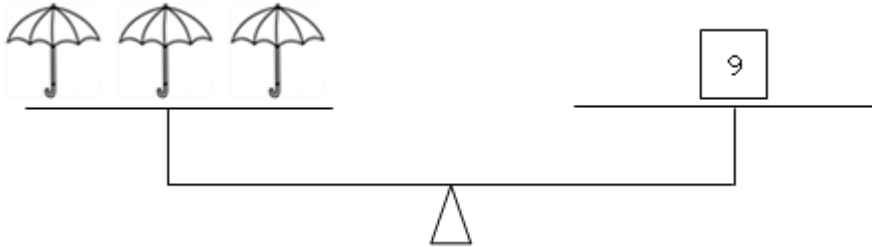
2.





$$\text{cat} = ? \square$$

BRAIN TWISTER: BALANCING PUZZLES

3.

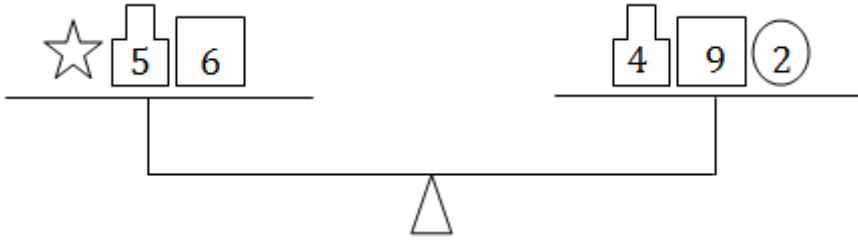


 = _____

 = _____

BRAIN TWISTER: BALANCING PUZZLES

4.



☆ = _____

5.

Use the number in the box to balance the scale:

a.

2	4	5	3
---	---	---	---

